算数（角の大きさ④・三角じょうぎ）

ポ 三角じょうぎの角度はおぼえよう!!

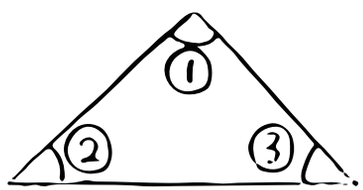

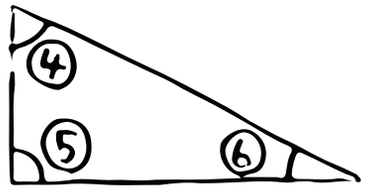

①

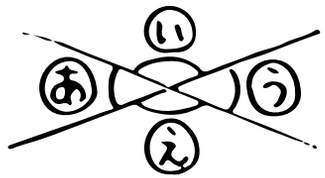

____ ② ____ ③ ____ ④ ____ ⑤ ____ ⑥ ____

左の図で、
⑦ ____ と、⑧ ____ と
の角度は同じになるんだ!

角度はいくつかな？

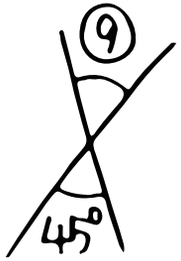

⑨ ____

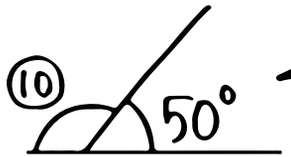

⑩ ____

おとなりさんの角度は
⑪ ____ からひけばいいんだ!

⑫

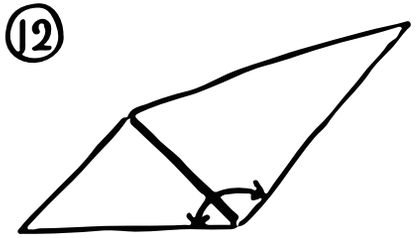

⑫式 ____

⑬

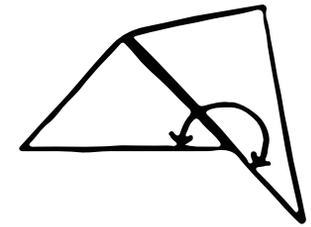

⑬式 ____

⑭

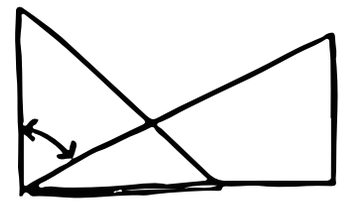

⑭式 ____

⑮

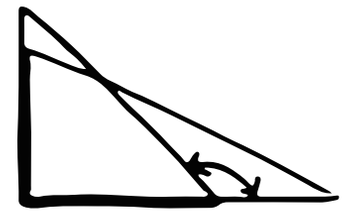

⑮式 ____

© 葉一「とある男が授業をしてみた」http://www.19ch.tv